3-Dimensional Shapes Worksheet

Name_____

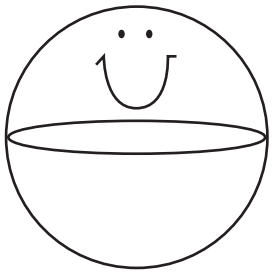

Look at the shapes in the boxes. Write how many faces, edges, and vertices there are for each shape. Cut and paste the name of the shape inside the smaller box.

paste

_____ faces _____ edges

_____ vertices

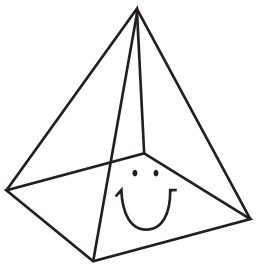

paste

_____ faces _____ edges

_____ vertices

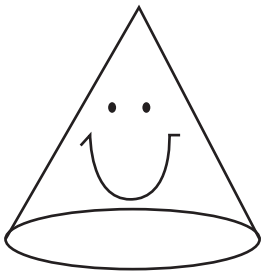

paste

_____ faces _____ edges

_____ vertices

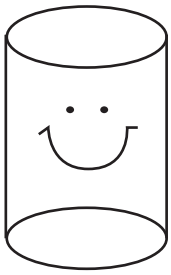

paste

_____ faces _____ edges

_____ vertices

sphere | cone | cylinder | pyramid

Copyright © 2019 LearningYay.com
All Rights Reserved